Is It A Right Angle?

An angle is where two lines meet.

A right angle is in the corner of a rectangle or square.

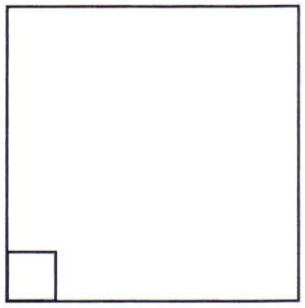

Look at the angles below. Decide whether each one is a **right angle**, **bigger than a right angle** or **smaller than a right angle**. Write down your answer on the line.

1. 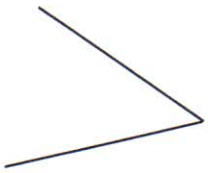 _____	2. 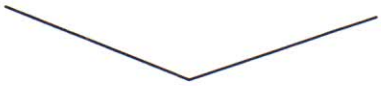 _____
3. 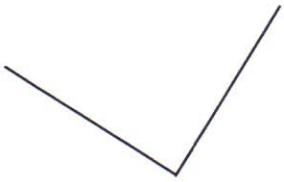 _____	4. 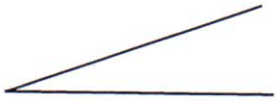 _____
5. 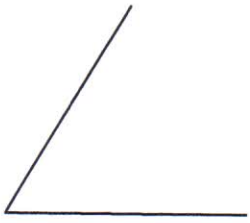 _____	6. 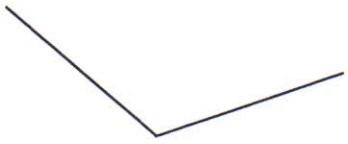 _____
7. 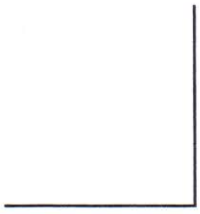 _____	8. 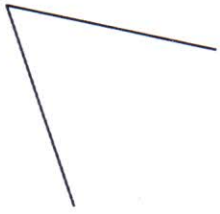 _____